Math / Logic

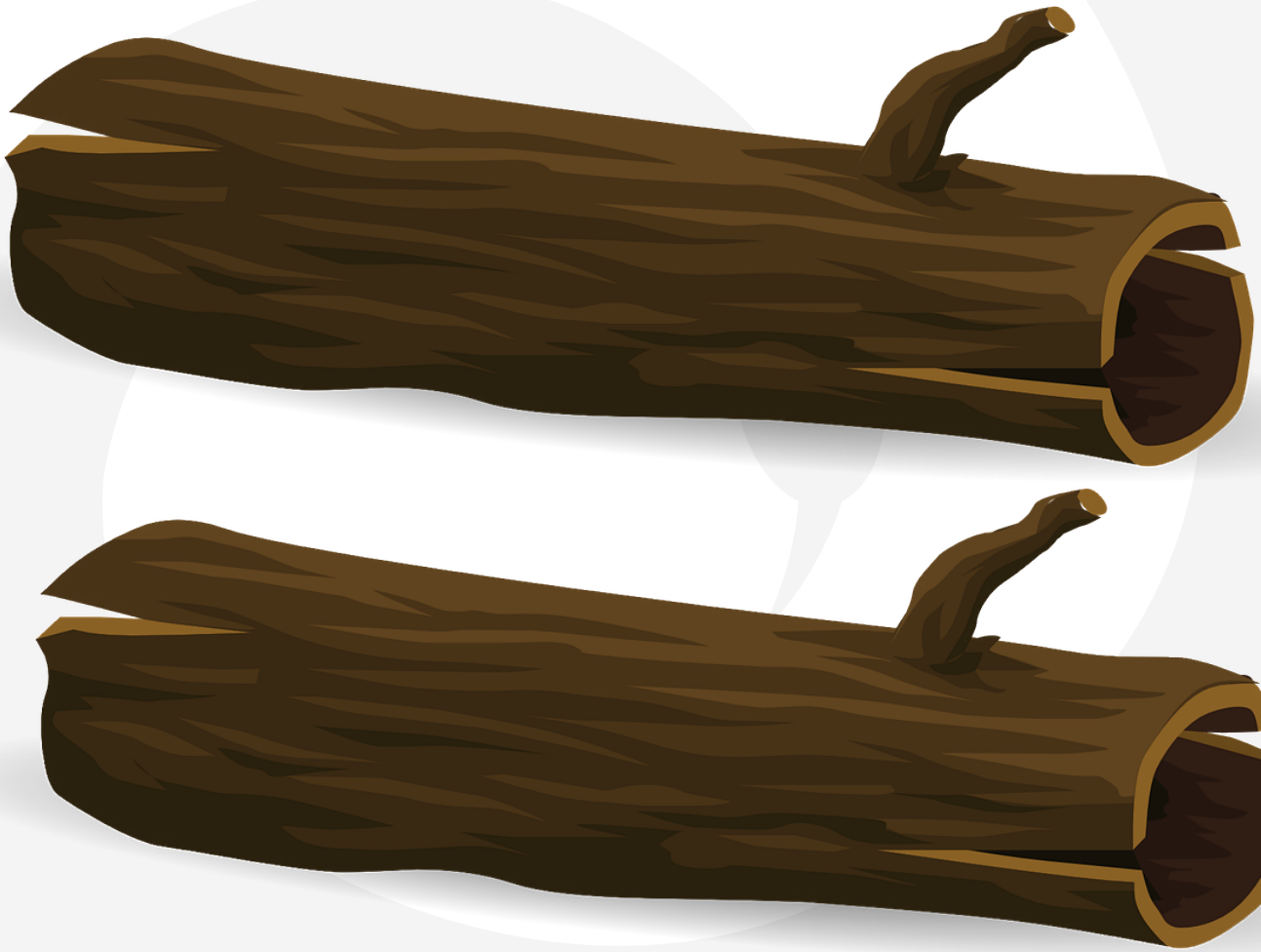

You need 3 logs to complete your building project.

How many logs do you have below?

How many more logs do you need?

Math / Logic

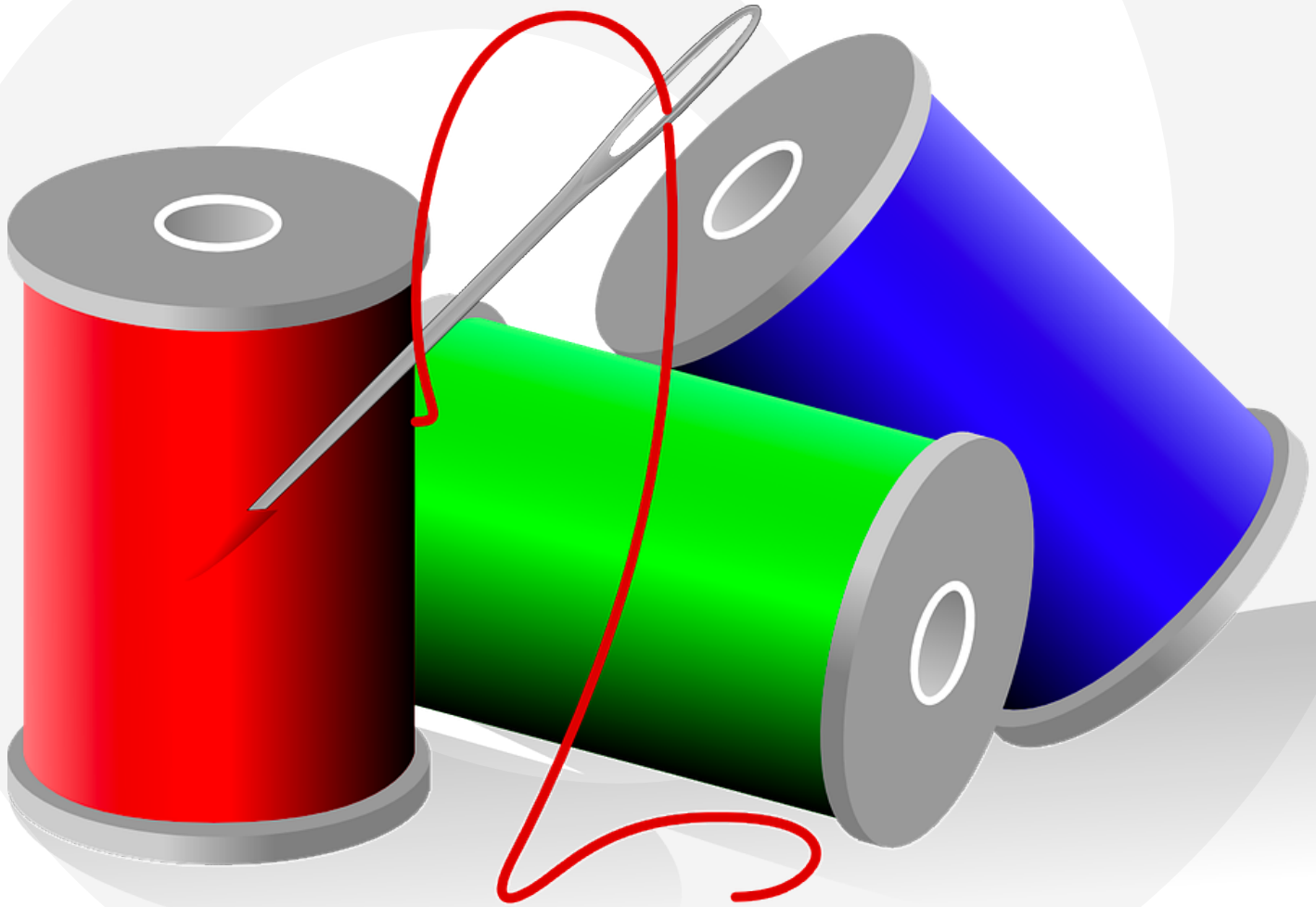

Daymond John needs lots of thread to sew his new clothing designs.

How many rolls of thread does he have below and what colors are they?

How many needles are there?

Math / Logic

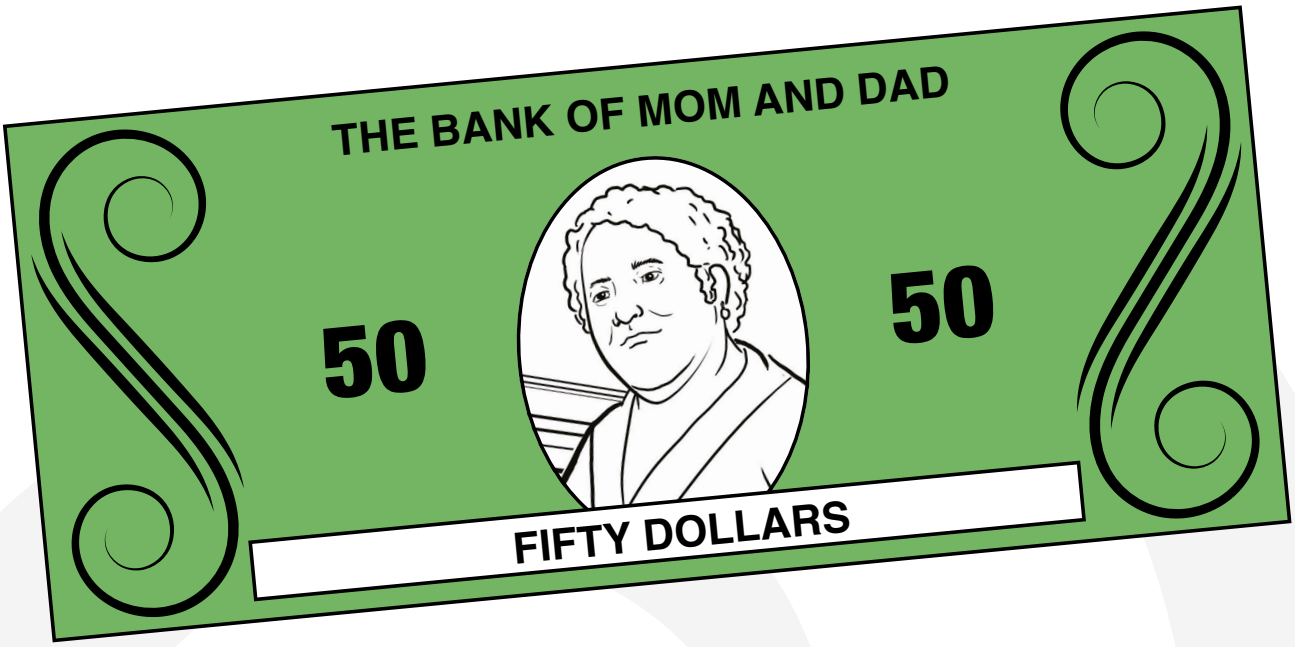

Many many $50 notes do you need to pay $150?

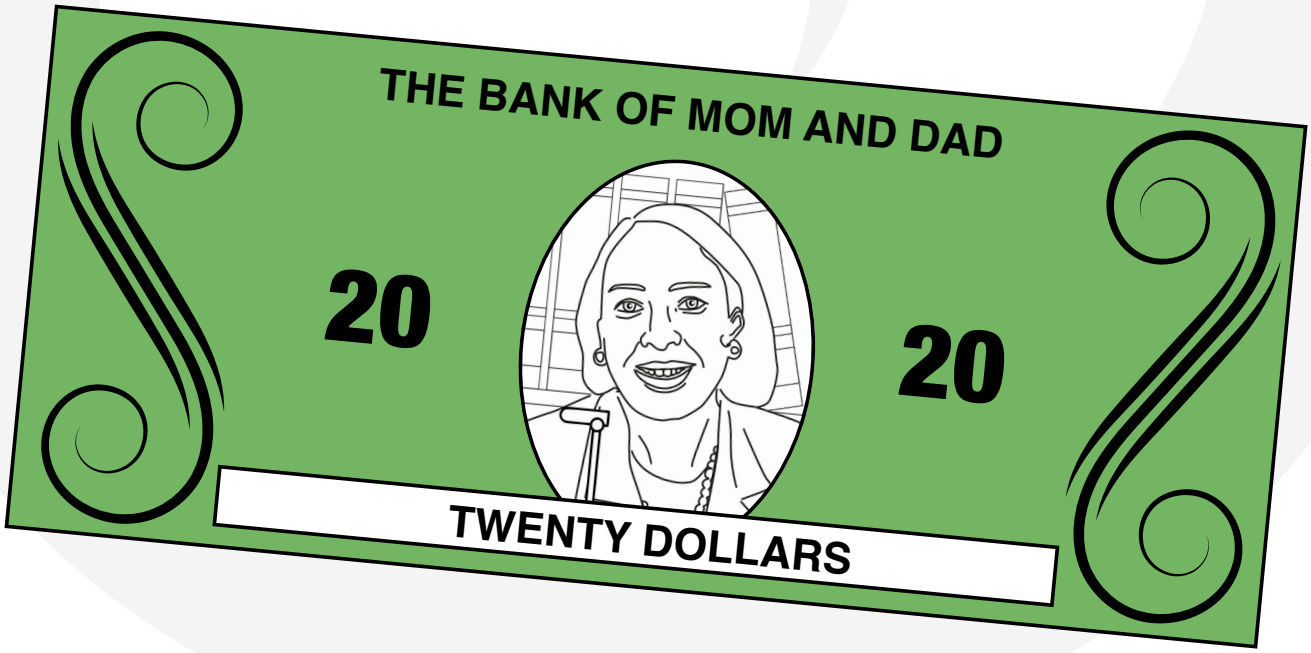

Many many $20 notes do you need to pay $100?

Math / Logic

Dr. Patricia Bath is working out a formula mix.

The fluid needs an equal amount of red and blue fluid.

She put too much red fluid in and needs to fix it.

Each drop of green fluid will undo (minus) the effect of 4 drops of red fluid.

The potion currently has 4 drops of blue fluid and 12 drops of red fluid.

How many drops of green fluid are needed to make red and blue equal?